Do Now

Study each of the following patterns and give the next term in the pattern. Be ready to explain how your found your answer.

1.

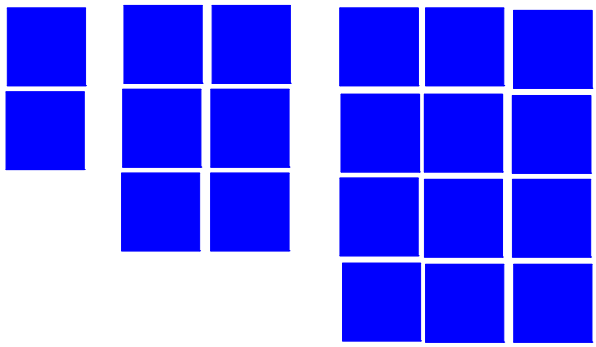

2.

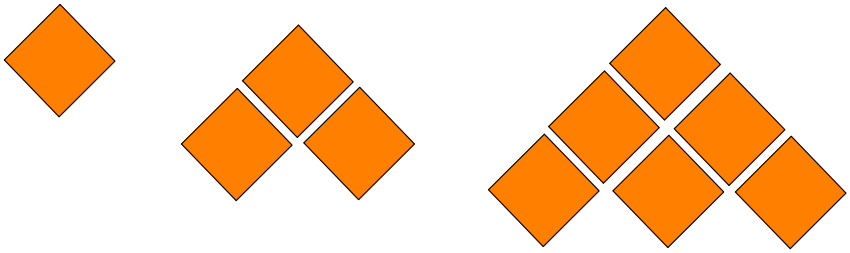

3.

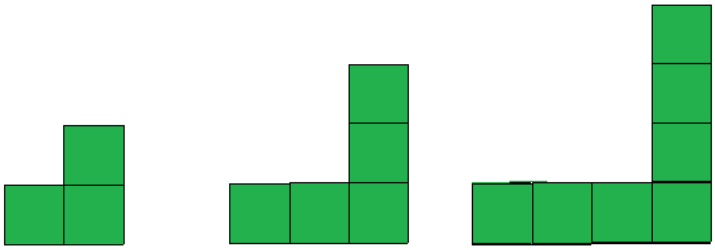

4. 2, 6, 12, 20, _____

5. 1, 3, 6, 10, _____

6. 3, 8, 15, 24, _____

Rahn © 2009